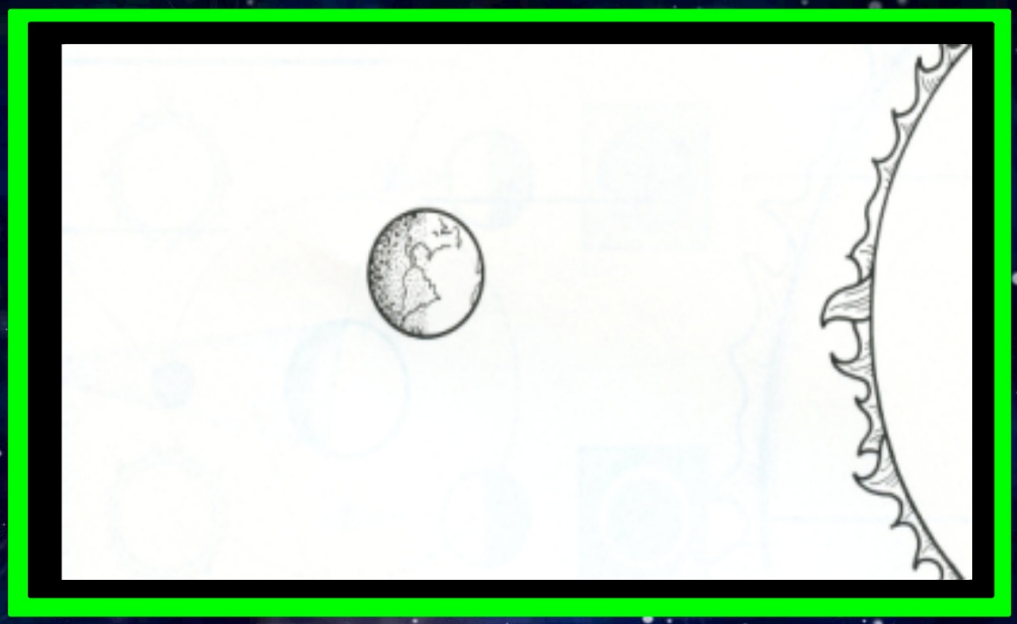

Draw a moon to demonstrate where its position would be during a full moon.

use the transluency slider to reveal the correct answer.

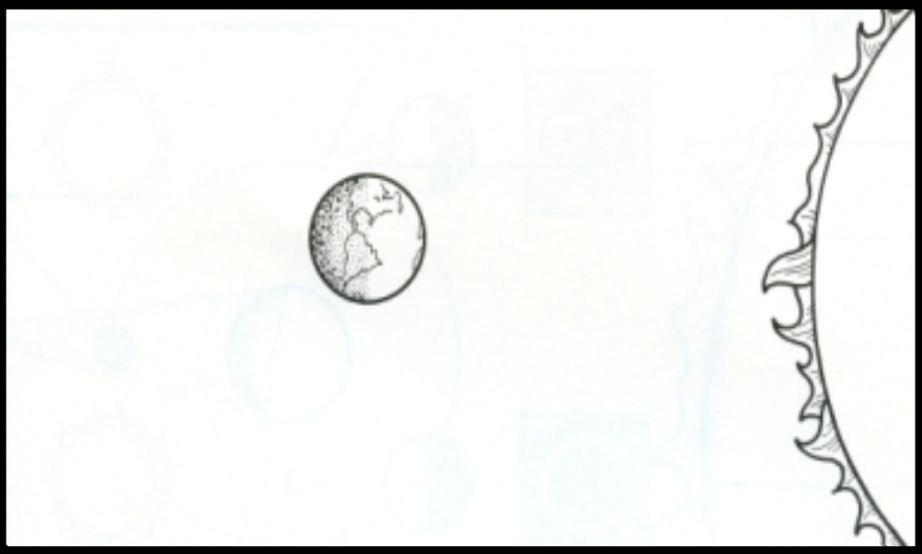

Draw a moon to demonstrate where its position would be during a new moon.

use the transluency slider to reveal the correct answer.

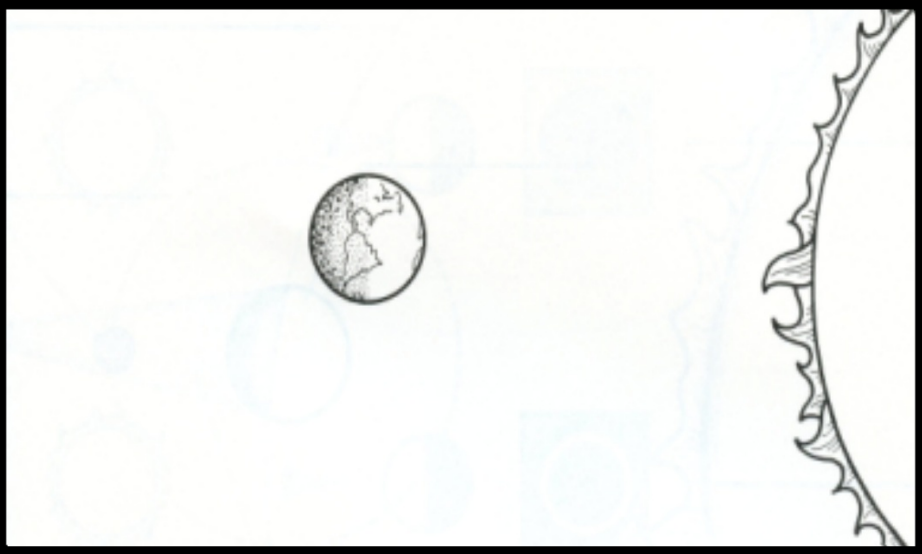

Draw a moon to demonstrate where its position would be during first quarter.

use the transluency slider to reveal the correct answer.

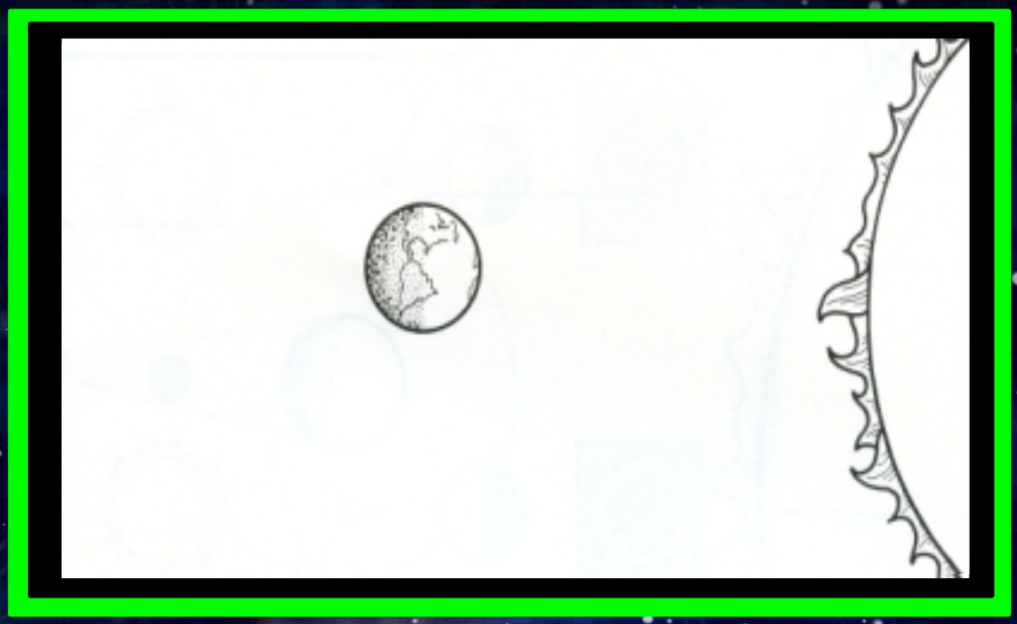

Draw a moon to demonstrate where its position would be during last quarter.

use the transluency slider to reveal the correct answer.